* 1444810201 *

Cambridge Checkpoint

UNIVERSITY OF CAMBRIDGE INTERNATIONAL EXAMINATIONS
Cambridge Checkpoint

CANDIDATE NAME	

CENTRE NUMBER						CANDIDATE NUMBER				

* 0 7 4 1 9 4 0 0 9 7 *

MATHEMATICS **1112/01**

Paper 1 **April 2012**

60 minutes

Candidates answer on the Question Paper.

Additional Materials: Geometrical Instruments
Tracing paper

READ THESE INSTRUCTIONS FIRST

Write your Centre number, candidate number and name on all the work you hand in.
Write in dark blue or black pen.
You may use a soft pencil for any diagrams, graphs or rough working.
Do not use staples, paper clips, highlighters, glue or correction fluid.

DO **NOT** WRITE IN ANY BARCODES.

Answer **all** questions.
NO CALCULATOR ALLOWED.

You should show all your working in the booklet.
The number of marks is given in brackets [ ] at the end of each question or part question.
The total number of marks for this paper is 50.

For Examiner's Use	
1	
2	
3	
4	
5	
6	
7	
8	
9	
10	
11	
12	
13	
14	
15	
16	
17	
18	
19	
20	
21	
Total	

This document consists of **13** printed pages and **3** blank pages.

© UCLES 2012

UNIVERSITY of CAMBRIDGE International Examinations

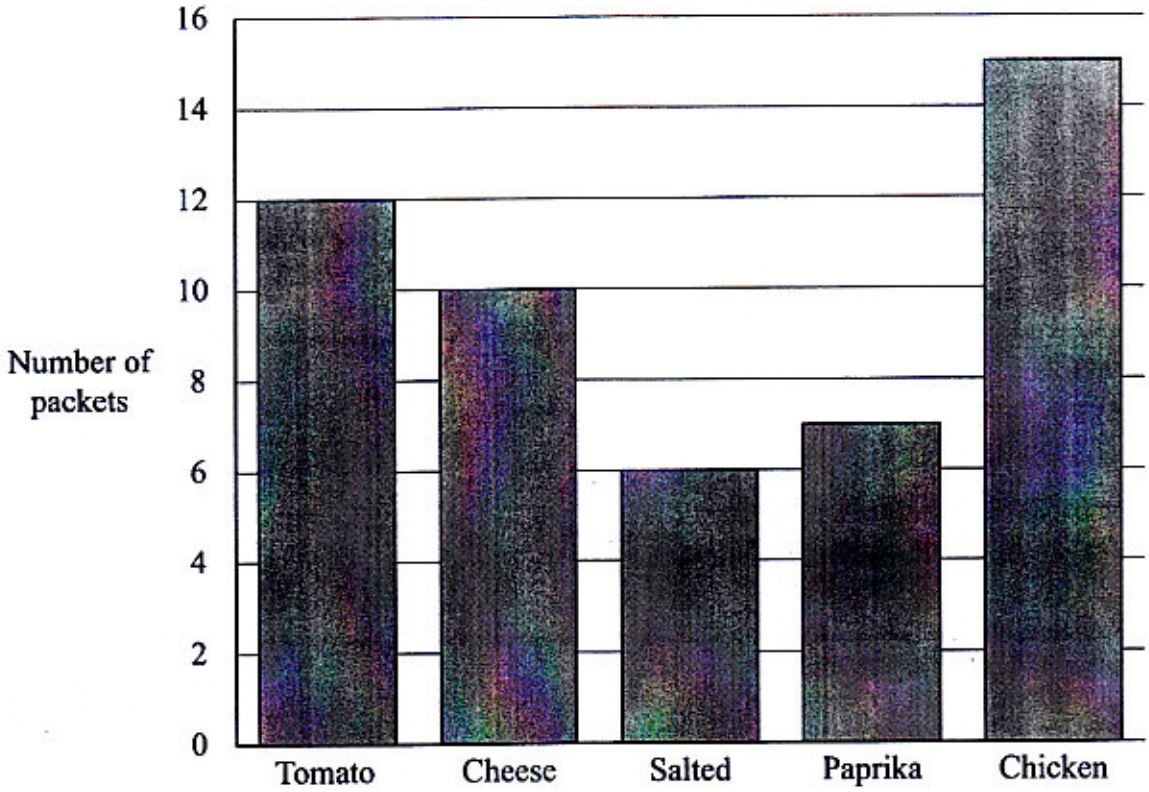

1 This graph shows the number of packets of crisps that were sold in one week.

(a) How many more packets of Cheese were sold than packets of Paprika crisps?

3 ..... [1]

(b) Which flavour was twice as popular as Salted?

Tomato ..... [1]

DO NOT WRITE IN THIS MARGIN

2 **(a)** At 10 pm the temperature is 2 °C.
At midnight the temperature has fallen by 3 °C.

What is the temperature at midnight? 2 − 3 = −1

−1 ..... °C [1]

(b) The temperature in a freezer is −15 °C.
The temperature in the freezer increases by 3 °C.

Work out the temperature in the freezer now. −15 + 3 = −12

−12 ..... °C [1]

3 A recipe lists the ingredients needed to make 24 cakes.

100 g	Flour
50 g	Margarine
50 g	Sugar
1	Egg

(a) Joanna makes 48 cakes.

Work out how much flour she needs. $\frac{48}{24} \times 100$

200 ..... g [1]

(b) Luca has 7 eggs and plenty of the other ingredients.

Work out the maximum number of cakes he can make.

7 × 24 =

168 ..... cakes [1]

4 Choose one of these words to complete each sentence.

Certain Likely Unlikely Impossible

It is Impossible that the day after Wednesday is Sunday.

My teacher chooses a number between one and one hundred.

It is Unlikely that I will guess the number correctly. [1]

5 A package is delivered 3 hours 25 minutes after it is collected.
It is collected at 1539.

At what time is the package delivered?

15.39
3.25 +
18.64

19.04 [1]

6 Here is a formula.

$$a = 2b - c$$

Find the value of a when

(a) $b = 11$ and $c = 3$

2(11) − 3

19 [1]

(b) $b = 12$ and $c = -4$

2(12) − (−4)

28 [1]

7 Tido is shopping at a furniture store.

(a) He has $360 to spend.
He buys a table for $204.99

Work out how much money he has left after buying the table.

360.00
204.99
155.01

$ 155.01 [1]

(b) Work out the cost of 4 mirrors at $35.99 each.

35.99
4 ×
143.96

$ 143.96 [1]

(c) A bed costs $560.
The price is reduced by 25% in a sale.

Work out the **sale price** of the bed.

Reduce = $\frac{25}{100} \times 560$

= 140

$ 420 [2]

Sale = Original Cost − Reduce

= 560 − 140

8 **(a)** Complete this table of values for the graph $y = -4x - 2$

x	-2	-1	0	1	2
y	6	2	-2	-6	-10

[1]

(b)

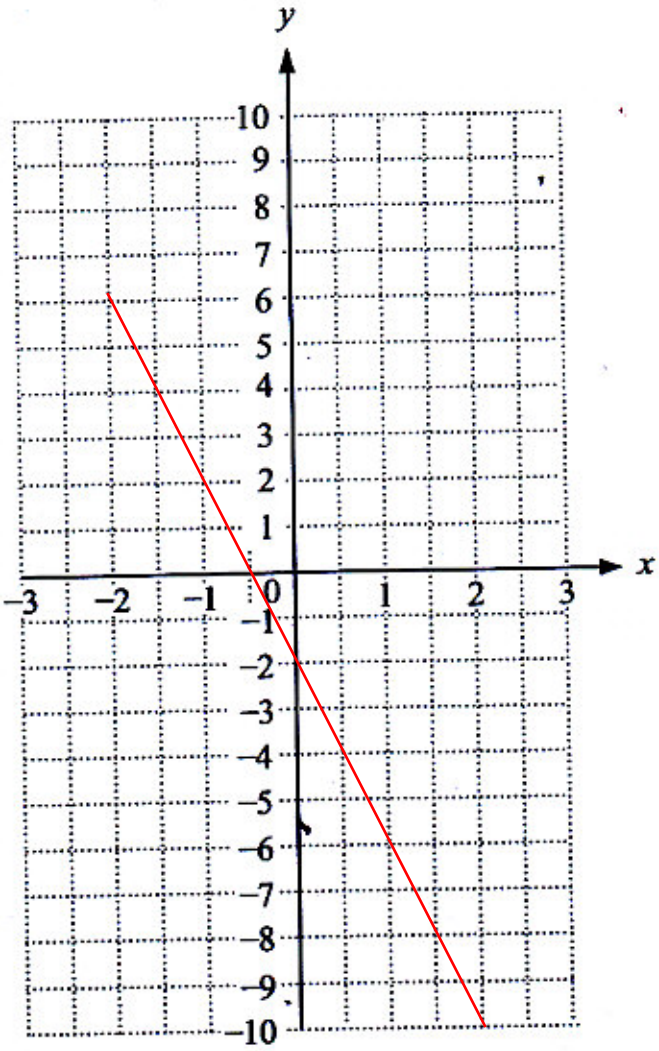

Use your table of values to draw the graph of $y = -4x - 2$

[1]

DO NOT WRITE IN THIS MARGIN

9 Complete the following statements.

(a) 0.75 m × 100 = 75 cm [1]

(b) 1.357 kg × 1000 = 1357 g [1]

(c) 4000 kg ÷ 1000 = 4 tonnes [1]

(d) 2.5 m^2 × 10000 = 25000 cm^2 [1]

10 Complete this table of equivalent fractions, decimals and percentages.

The first row is done for you.

Fraction	Decimal	Percentage
$\frac{3}{8}$	0.375	37.5 %
43/100	0.43	43 %
9/100	0.09	9 %

[2]

11 Work out

(a) 2.59 × 0.4

```
 259
   4
 ----
1136
```

1.136 [1]

(b) 44.4 ÷ 1.2

```
     37
12 ) 444
     36
     ---
      84
      84
      --
       0
```

37 [1]

12

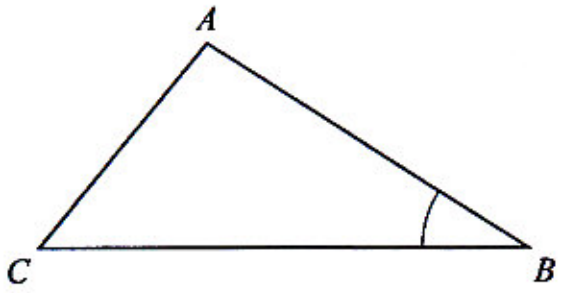

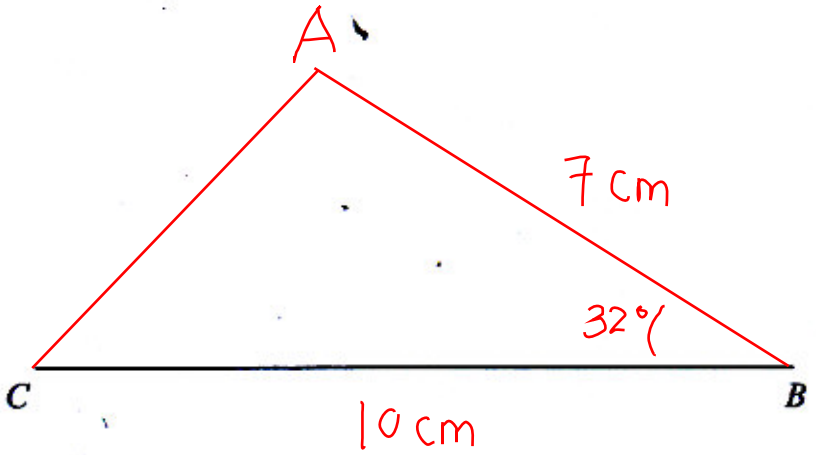

The sketch shows a triangle ABC.

$AB = 7$ cm, $CB = 10$ cm and angle $ABC = 32°$.

Draw triangle ABC accurately.

The line CB has been drawn accurately for you.

[2]

DO NOT WRITE IN THIS MARGIN

13

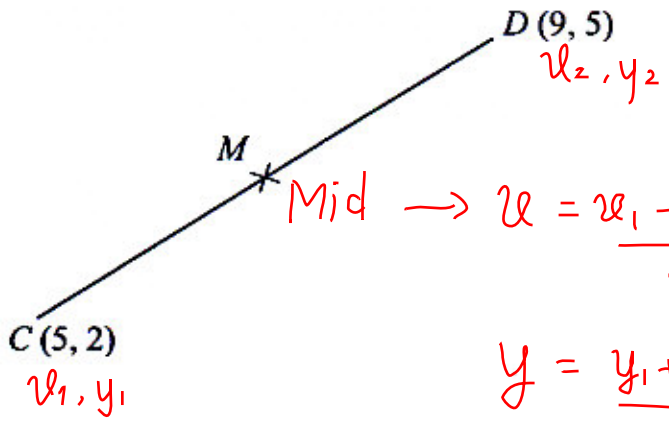

Chaz draws a line CD.

Mid $\rightarrow x = \frac{x_1 + x_2}{2} = 7$

$y = \frac{y_1 + y_2}{2} = 3\frac{1}{2}$

Point C has the co-ordinates (5 , 2).
Point D has the co-ordinates (9 , 5).
Point M is the midpoint of the line CD.

Work out the co-ordinates of the point M.

$M = ($ 7 , $3\frac{1}{2}$ $)$ [2]

14 **(a)** Write down all the factors of 18

1×18
2×9
3×6

1, 2, 3, 6, 9, 18 [1]

(b) Write 54 as a product of its prime factors.

3 18
3 6
3 2

2×3^3 [2]

15 Use the information that

$$22.1 \times 32.5 = 718.25$$

to **write down** the answers to the following questions.

(a) $22.1 \times 325 =$ 7182.5 ..... [1]

(b) $718.25 \div 22.1 =$ 32.5 ..... [1]

(c) $2.21 \times 3.25 =$ 7.1825 ..... [1]

(d) $718.25 \div 3.25 =$ 221 ..... [1]

(e) $2210 \times 325 =$ 718250 ..... [1]

DO NOT WRITE IN THIS MARGIN

16 **(a)** Write the ratio 8 : 12 in its simplest form.

$\div 4$

2 : 3 [1]

(b) On a school trip the ratio of adults to children is 1 : 6
There are 30 children on the trip.

Work out the number of adults.

Adult : Children = 1 : 6

x : 30 = 1 : 6

$x = \frac{30}{6}$

5 adults [1]

17 Work out the following.
Give your answers as fractions in their simplest form.

(a) $\frac{\cancel{5}^{1}}{\cancel{8}_{2}} \times \frac{\cancel{4}^{1}}{\cancel{15}_{3}}$

$\frac{1}{6}$ [2]

(b) $1\frac{2}{3} + 2\frac{2}{9}$

$\frac{5}{3} \div \frac{20}{9}$

$\frac{\cancel{5}^{1}}{\cancel{3}_{1}} \times \frac{\cancel{9}^{3}}{\cancel{20}_{4}}$

$\frac{3}{4}$ [2]

18 Solve the simultaneous equations.

$$7x + 2y = 31$$
$$3x + 2y = 19$$

$-$

$4x = 12$

$x = 3$

$\rightarrow 3(3) + 2y = 19$

$9 + 2y = 19$

$2y = 10$

$y = 5$

$x =$ 3

$y =$ 5 **[3]**

19 **(a)** Work out

$$4.2 + 5 \times 1.1$$

$4.2 + 5.5$

9.7 **[1]**

(b) Put **one pair** of brackets in this calculation to make it correct.

$$18 \div 6 + 3 \times 7 = 14$$ **[1]**

DO NOT WRITE IN THIS MARGIN

20 Given that x is a whole number, work out the values of x which satisfy this inequality.

$$4 < 2x \leq 8 \quad \div 2$$

$$2 < x \leq 4$$

Put a ring around the correct answer.

3 | 2, 3 | 2, 3, 4

3, 4 | 5, 6, 7, 8 [1]

21 A spinner contains five sections numbered 1 to 5.
It is **not** a fair spinner.

Josef makes a table to show the probabilities of the spinner landing on each of the numbers 1 to 5.

Number	1	2	3	4	5
Probability	0.4	0.1	0.2	0.1	0.2

the sum = 1

The probability that the spinner lands on 2 is **half** the probability that it lands on 5.

Complete the table to show all of the probabilities. [2]